Downloaded from https:// www.studiestoday.com

Data Handling

Chapter 9

0650CH09

9.1 Introduction

You must have observed your teacher recording the attendance of students in your class everyday, or recording marks obtained by you after every test or examination. Similarly, you must have also seen a cricket score board. Two score boards have been illustrated here :

Name of the bowlers	Overs	Maiden overs	Runs given	Wickets taken
A	10	2	40	3
B	10	1	30	2
C	10	2	20	1
D	10	1	50	4

Name of the batsmen	Runs	Balls faced	Time (in min.)
E	45	62	75
F	55	70	81
G	37	53	67
H	22	41	55

You know that in a game of cricket the information recorded is not simply about who won and who lost. In the score board, you will also find some equally important information about the game. For instance, you may find out the time taken and number of balls faced by the highest run-scorer.

© NCERT not to be republished

Downloaded from https:// www.studiestoday.com

Downloaded from https:// www.studiestoday.com

Similarly, in your day to day life, you must have seen several kinds of tables consisting of numbers, figures, names etc.

These tables provide 'Data'. *A data is a collection of numbers gathered to give some information.*

9.2 Recording Data

Let us take an example of a class which is preparing to go for a picnic. The teacher asked the students to give their choice of fruits out of banana, apple, orange or guava. Uma is asked to prepare the list. She prepared a list of all the children and wrote the choice of fruit against each name. This list would help the teacher to distribute fruits according to the choice.

Raghav	—	Banana	Bhawana	—	Apple
Preeti	—	Apple	Manoj	—	Banana
Amar	—	Guava	Donald	—	Apple
Fatima	—	Orange	Maria	—	Banana
Amita	—	Apple	Uma	—	Orange
Raman	—	Banana	Akhtar	—	Guava
Radha	—	Orange	Ritu	—	Apple
Farida	—	Guava	Salma	—	Banana
Anuradha	—	Banana	Kavita	—	Guava
Rati	—	Banana	Javed	—	Banana

If the teacher wants to know the number of bananas required for the class, she has to read the names in the list one by one and count the total number of bananas required. To know the number of apples, guavas and oranges separately she has to repeat the same process for each of these fruits. How tedious and time consuming it is! It might become more tedious if the list has, say, 50 students.

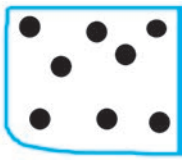

Banana

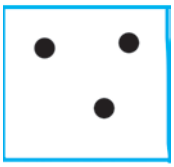

Orange

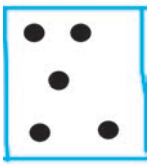

Apple

So, Uma writes only the names of these fruits one by one like, banana, apple, guava, orange, apple, banana, orange, guava, banana, banana, apple, banana, apple, banana, orange, guava, apple, banana, guava, banana.

Do you think this makes the teacher's work easier? She still has to count the fruits in the list one by one as she did earlier.

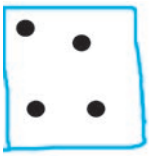

Salma has another idea. She makes four squares on the floor. Every square is kept for fruit of one kind only. She asks the students to put one pebble in the square which matches their

Downloaded from https:// www.studiestoday.com

Downloaded from https:// www.studiestoday.com

choices. i.e. a student opting for banana will put a pebble in the square marked for banana and so on.

Guava

By counting the pebbles in each square, Salma can quickly tell the number of each kind of fruit required. She can get the required information quickly by systematically placing the pebbles in different squares.

Try to perform this activity for 40 students and with names of any four fruits. Instead of pebbles you can also use bottle caps or some other tokens.

9.3 Organisation of Data

To get the same information which Salma got, Ronald needs only a pen and a paper. He does not need pebbles. He also does not ask students to come and place the pebbles. He prepares the following table.

Banana	✓ ✓ ✓ ✓ ✓ ✓ ✓ ✓	8
Orange	✓ ✓ ✓	3
Apple	✓ ✓ ✓ ✓ ✓	5
Guava	✓ ✓ ✓ ✓	4

Do you understand Ronald's table?

What does one (✓) mark indicate?

Four students preferred guava. How many (✓) marks are there against guava?

How many students were there in the class? Find all this information.

Discuss about these methods. Which is the best? Why? Which method is more useful when information from a much larger data is required?

Example 1 : A teacher wants to know the choice of food of each student as part of the mid-day meal programme. The teacher assigns the task of collecting this information to Maria. Maria does so using a paper and a pencil. After arranging the choices in a column, she puts against a choice of food one (I) mark for every student making that choice.

Choice	Number of students
Rice only	IIIIIIIIIIIIIIII
Chapati only	IIIIIIIIIIIII
Both rice and chapati	IIIIIIIIIIIIIIIIIIII

Downloaded from https:// www.studiestoday.com

Downloaded from https:// www.studiestoday.com

Umesh, after seeing the table suggested a better method to count the students. He asked Maria to organise the marks (I) in a group of ten as shown below :

Choice	Tally marks	Number of students
Rice only	IIIIIIIIII IIIIIII	17
Chapati only	IIIIIIIIII III	13
Both rice and chapati	IIIIIIIIII IIIIIIIIII	20

Rajan made it simpler by asking her to make groups of five instead of ten, as shown below :

Choice	Tally marks	Number of students
Rice only	IIIII IIIII IIIII II	17
Chapati only	IIIII IIIII III	13
Both rice and chapati	IIIII IIIII IIIII IIIII	20

Teacher suggested that the fifth mark in a group of five marks should be used as a cross, as shown by '~~IIII~~'. These are **tally marks**. Thus, ~~IIII~~ II shows the count to be five plus two (i.e. seven) and ~~IIII~~ ~~IIII~~ shows five plus five (i.e. ten).

With this, the table looks like :

Choice	Tally marks	Number of students
Rice only	~~IIII~~ ~~IIII~~ ~~IIII~~ II	17
Chapati only	~~IIII~~ ~~IIII~~ III	13
Both rice and chapati	~~IIII~~ ~~IIII~~ ~~IIII~~ ~~IIII~~	20

Example 2 : Ekta is asked to collect data for size of shoes of students in her Class VI. Her finding are recorded in the manner shown below :

5	4	7	5	6	7	6	5	6	6	5
4	5	6	8	7	4	6	5	6	4	6
5	7	6	7	5	7	6	4	8	7	

© NCERT not to be republished

Downloaded from https:// www.studiestoday.com

Downloaded from https:// www.studiestoday.com

Javed wanted to know (i) the size of shoes worn by the maximum number of students. (ii) the size of shoes worn by the minimum number of students. Can you find this information?

Ekta prepared a table using tally marks.

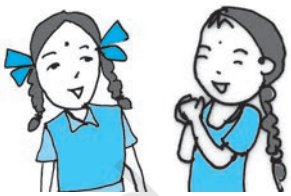

Shoe size	Tally marks	Number of students
4	卌	5
5	卌 |||	8
6	卌 卌	10
7	卌 ||	7
8	||	2

Now the questions asked earlier could be answered easily.

You may also do some such activity in your class using tally marks.

Do This

1. Collect information regarding the number of family members of your classmates and represent it in the form of a table. Find to which category most students belong.

Number of family members	Tally marks	Number of students with that many family members

Make a table and enter the data using tally marks. Find the number that appeared

(a) the minimum number of times? (b) the maximum number of times?

(c) same number of times?

9.4 Pictograph

A cupboard has five compartments. In each compartment a row of books is arranged.

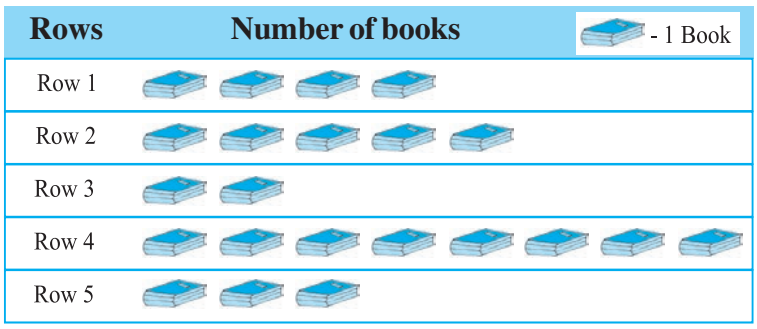

The details are indicated in the adjoining table :

Downloaded from https:// www.studiestoday.com

Downloaded from https:// www.studiestoday.com

Which row has the greatest number of books? Which row has the least number of books? Is there any row which does not have books?

You can answer these questions by just studying the diagram. The picture visually helps you to understand the data. It is a **pictograph**.

A pictograph represents data through pictures of objects. It helps answer the questions on the data at a glance.

Do This

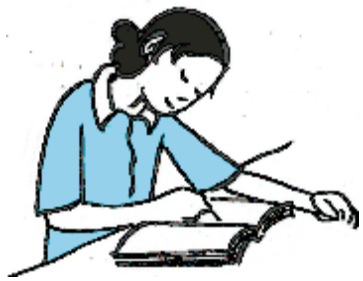

Pictographs are often used by dailies and magazines to attract readers attention.

Collect one or two such published pictographs and display them in your class. Try to understand what they say.

It requires some practice to understand the information given by a pictograph.

9.5 Interpretation of a Pictograph

Example 3 : The following pictograph shows the number of absentees in a class of 30 students during the previous week :

Days	Number of absentees (- 1 Absentee)
Monday	
Tuesday	
Wednesday	
Thursday	
Friday	
Saturday	

(a) On which day were the maximum number of students absent?
(b) Which day had full attendance?
(c) What was the total number of absentees in that week?

Solution : (a) Maximum absentees were on saturday. (There are 8 pictures in the row for saturday; on all other days, the number of pictures are less).

(b) Against thursday, there is no picture, i.e. no one is absent. Thus, on that day the class had full attendance.

(c) There are 20 pictures in all. So, the total number of absentees in that week was 20.

© NCERT not to be republished

Downloaded from https:// www.studiestoday.com

Downloaded from https:// www.studiestoday.com

Example 4 : The colours of fridges preferred by people living in a locality are shown by the following pictograph :

Colours	Number of people (☺ - 10 People)
Blue	☺ ☺ ☺ ☺ ☺
Green	☺ ☺ ☺
Red	☺ ☺ ☺ ☺ ☺ ☺
White	☺ ☺

(a) Find the number of people preferring blue colour.

(b) How many people liked red colour?

Solution : (a) Blue colour is preferred by 50 people.

[☺ = 10, so 5 pictures indicate 5 × 10 people].

(b) Deciding the number of people liking red colour needs more care.

For 5 complete pictures, we get 5 × 10 = 50 people.

For the last incomplete picture, we may roughly take it as 5.

So, number of people preferring red colour is nearly 55.

Think, discuss and write

In the above example, the number of people who like red colour was taken as 50 + 5. If your friend wishes to take it as 50 + 8, is it acceptable?

Example 5 : A survey was carried out on 30 students of class VI in a school. Data about the different modes of transport used by them to travel to school was displayed as pictograph.

What can you conclude from the pictograph?

Modes of travelling	Number of students (☺ - 1 Student)
Private car	☺ ☺ ☺ ☺
Public bus	☺ ☺ ☺ ☺ ☺
School bus	☺ ☺ ☺ ☺ ☺ ☺ ☺ ☺ ☺ ☺ ☺
Cycle	☺ ☺ ☺
Walking	☺ ☺ ☺ ☺ ☺ ☺ ☺

© NCERT not to be republished

Downloaded from https:// www.studiestoday.com

Downloaded from https:// www.studiestoday.com

Solution : From the pictograph we find that:

(a) The number of students coming by private car is 4.

(b) Maximum number of students use the school bus. This is the most popular way.

(c) Cycle is used by only three students.

(d) The number of students using the other modes can be similarly found.

Example 6 : Following is the pictograph of the number of wrist watches manufactured by a factory in a particular week.

Days	Number of wrist watches manufactured	- 100 Wrist watches
Monday		
Tuesday		
Wednesday		
Thursday		
Friday		
Saturday		

(a) On which day were the least number of wrist watches manufactured?

(b) On which day were the maximum number of wrist watches manufactured?

(c) Find out the approximate number of wrist watches manufactured in the particular week?

Solution : We can complete the following table and find the answers.

Days	Number of wrist watches manufactured
Monday	600
Tuesday	More than 700 and less than 800
Wednesday	.....
Thursday	.....
Friday	.....
Saturday	.....

© NCERT not to be republished

Downloaded from https:// www.studiestoday.com

Downloaded from https:// www.studiestoday.com

EXERCISE 9.1

1. In a Mathematics test, the following marks were obtained by 40 students. Arrange these marks in a table using tally marks.

8	1	3	7	6	5	5	4	4	2
4	9	5	3	7	1	6	5	2	7
7	3	8	4	2	8	9	5	8	6
7	4	5	6	9	6	4	4	6	6

   (a) Find how many students obtained marks equal to or more than 7.

   (b) How many students obtained marks below 4?

2. Following is the choice of sweets of 30 students of Class VI.

   Ladoo, Barfi, Ladoo, Jalebi, Ladoo, Rasgulla, Jalebi, Ladoo, Barfi, Rasgulla, Ladoo, Jalebi, Jalebi, Rasgulla, Ladoo, Rasgulla, Jalebi, Ladoo, Rasgulla, Ladoo, Ladoo, Barfi, Rasgulla, Rasgulla, Jalebi, Rasgulla, Ladoo, Rasgulla, Jalebi, Ladoo.

   (a) Arrange the names of sweets in a table using tally marks.

   (b) Which sweet is preferred by most of the students?

3. Catherine threw a dice 40 times and noted the number appearing each time as shown below :

1	3	5	6	6	3	5	4	1	6
2	5	3	4	6	1	5	5	6	1
1	2	2	3	5	2	4	5	5	6
5	1	6	2	3	5	2	4	1	5

   Make a table and enter the data using tally marks. Find the number that appeared.

   (a) The minimum number of times (b) The maximum number of times

   (c) Find those numbers that appear an equal number of times.

4.

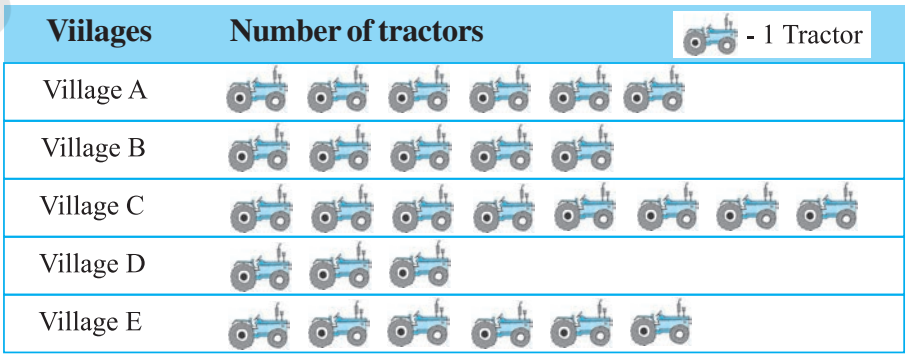

Following pictograph shows the number of tractors in five villages.

Downloaded from https:// www.studiestoday.com

Downloaded from https:// www.studiestoday.com

Observe the pictograph and answer the following questions.

(i) Which village has the minimum number of tractors?

(ii) Which village has the maximum number of tractors?

(iii) How many more tractors village C has as compared to village B.

(iv) What is the total number of tractors in all the five villages?

5.

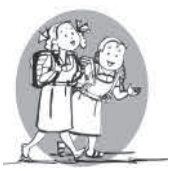

The number of girl students in each class of a co-educational middle school is depicted by the pictograph :

Classes	Number of girl students (- 4 Girls)
I	
II	
III	
IV	
V	
VI	
VII	
VIII	

Observe this pictograph and answer the following questions :

(a) Which class has the minimum number of girl students?

(b) Is the number of girls in Class VI less than the number of girls in Class V?

(c) How many girls are there in Class VII?

6. The sale of electric bulbs on different days of a week is shown below :

Days	Number of electric bulbs (- 2 Bulbs)
Monday	
Tuesday	
Wednesday	
Thursday	
Friday	
Saturday	
Sunday	

© NCERT not to be republished

Downloaded from https:// www.studiestoday.com

Downloaded from https:// www.studiestoday.com

Observe the pictograph and answer the following questions :

(a) How many bulbs were sold on Friday?
(b) On which day were the maximum number of bulbs sold?
(c) On which of the days same number of bulbs were sold?
(d) On which of the days minimum number of bulbs were sold?
(e) If one big carton can hold 9 bulbs. How many cartons were needed in the given week?

7. In a village six fruit merchants sold the following number of fruit baskets in a particular season :

Name of fruit merchants	Number of fruit baskets (- 100 Fruit baskets)
Rahim	
Lakhanpal	
Anwar	
Martin	
Ranjit Singh	
Joseph	

Observe this pictograph and answer the following questions :

(a) Which merchant sold the maximum number of baskets?
(b) How many fruit baskets were sold by Anwar?
(c) The merchants who have sold 600 or more number of baskets are planning to buy a godown for the next season. Can you name them?

9.6 Drawing a Pictograph

Drawing a pictograph is interesting. But sometimes, a symbol like (which was used in one of the previous examples) may represent multiple units and may be difficult to draw. Instead of it we can use simpler symbols. If represents say 5 students, how will you represent, say, 4 or 3 students?

We can solve such a situation by making an assumption that —

represents 5 students, represents 4 students,
represents 3 students, represents 2 students, represents 1 student, and then start the task of representation.

Example 7 : The following are the details of number of students present in a class of 30 during a week. Represent it by a pictograph.

Downloaded from https:// www.studiestoday.com

Downloaded from https:// www.studiestoday.com

Days	Number of students present
Monday	24
Tuesday	26
Wednesday	28
Thursday	30
Friday	29
Saturday	22

Solution : With the assumptions we have made earlier,

24 may be represented by 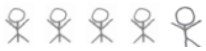

26 may be represented by 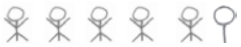 and so on.

Thus, the pictograph would be

Days	Number of students present
Monday	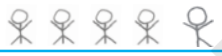
Tuesday	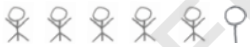
Wednesday	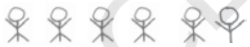
Thursday	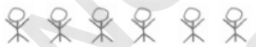
Friday	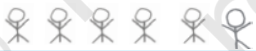
Saturday	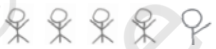

We had some sort of agreement over how to represent 'less than 5' by a picture. Such a sort of splitting the pictures may not be always possible. In such cases what shall we do?

Study the following example.

Example 8 : The following are the number of electric bulbs purchased for a lodging house during the first four months of a year.

Months	Number of bulbs
January	20
February	26
March	30
April	34

Represent the details by a pictograph.

Downloaded from https:// www.studiestoday.com

© NCERT not to be republished

Downloaded from https:// www.studiestoday.com

Solution : Picturising for January and March is not difficult. But representing 26 and 34 with the pictures is not easy.

We may round off 26 to nearest 5 i.e. to 25 and 34 to 35. We then show two and a half bulbs for February and three and a half for April.

Let 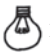 represent 10 bulbs.

January	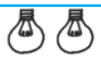
February	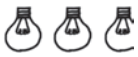
March	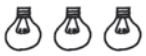
April	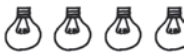

EXERCISE 9.2

1. Total number of animals in five villages are as follows :

Village A	:	80	Village B	:	120
Village C	:	90	Village D	:	40
Village E	:	60			

Prepare a pictograph of these animals using one symbol ⊗ to represent 10 animals and answer the following questions :

(a) How many symbols represent animals of village E?

(b) Which village has the maximum number of animals?

(c) Which village has more animals : village A or village C?

2. Total number of students of a school in different years is shown in the following table

Years	Number of students
1996	400
1998	535
2000	472
2002	600
2004	623

A. Prepare a pictograph of students using one symbol 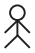 to represent 100 students and answer the following questions:

(a) How many symbols represent total number of students in the year 2002?

(b) How many symbols represent total number of students for the year 1998?

B. Prepare another pictograph of students using any other symbol each representing 50 students. Which pictograph do you find more informative?

9.7 A Bar Graph

Representing data by pictograph is not only time consuming but at times difficult too. Let us see some other way of representing data visually. Bars of *uniform width* can be drawn horizontally or vertically with *equal spacing* between them and then the length of each bar represents the given number. Such method of representing data is called a *bar diagram* or a *bar graph*.

© NCERT not to be republished

Downloaded from https:// www.studiestoday.com

Downloaded from https:// www.studiestoday.com

9.7.1 Interpretation of a bar graph

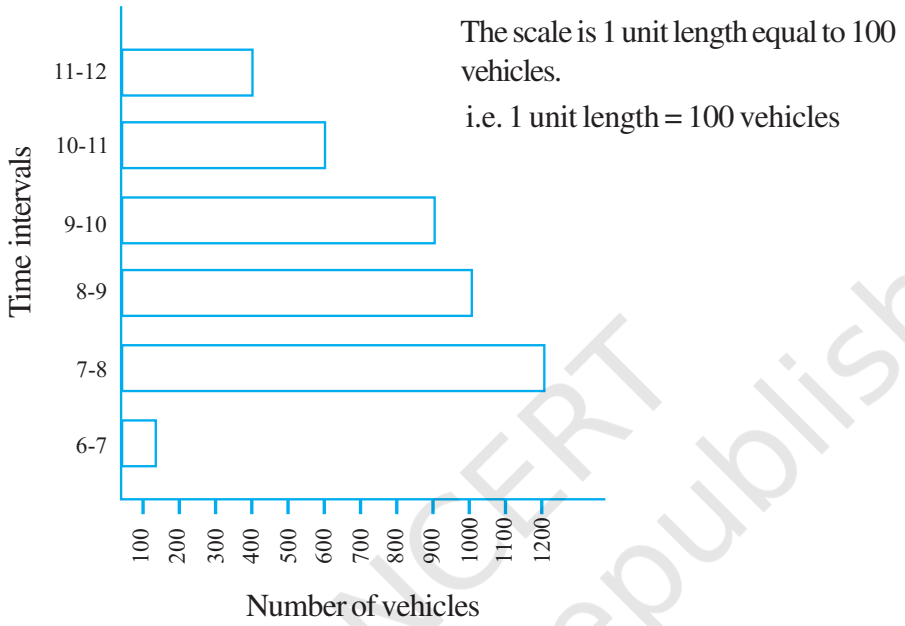

Let us look at the example of vehicular traffic at a busy road crossing in Delhi, which was studied by the traffic police on a particular day. The number of vehicles passing through the crossing every hour from 6 a.m. to 12.00 noon is shown in the bar graph. One unit of length stands for 100 vehicles.

We can see that maximum traffic is shown by the longest bar (i.e. 1200 vehicles) for the time interval 7-8 a.m. The second longer bar is for 8-9 a.m. Similarly, minimum traffic is shown by the smallest bar (i.e. 100 vehicles) for the time interval 6-7 a.m. The bar just longer than the smallest bar is between 11 a.m. - 12 noon.

The total traffic during the two peak hours (8.00-10.00 am) as shown by the two long bars is 1000+900 = 1900 vehicles.

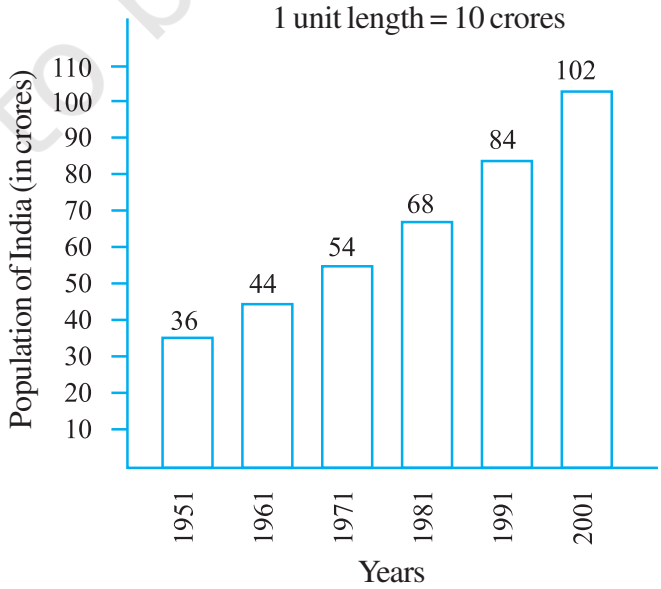

If the numbers in the data are large, then you may need a different scale. For example, take the case of the growth of the population of India. The numbers are in crores. So, if you take 1 unit length to

Downloaded from https:// www.studiestoday.com

Downloaded from https:// www.studiestoday.com

be one person, drawing the bars will not be possible. Therefore, choose the scale as 1 unit to represents 10 crores. The bar graph for this case is shown in the figure.

So, the bar of length 5 units represents 50 crores and of 8 units represents 80 crores.

Example 9

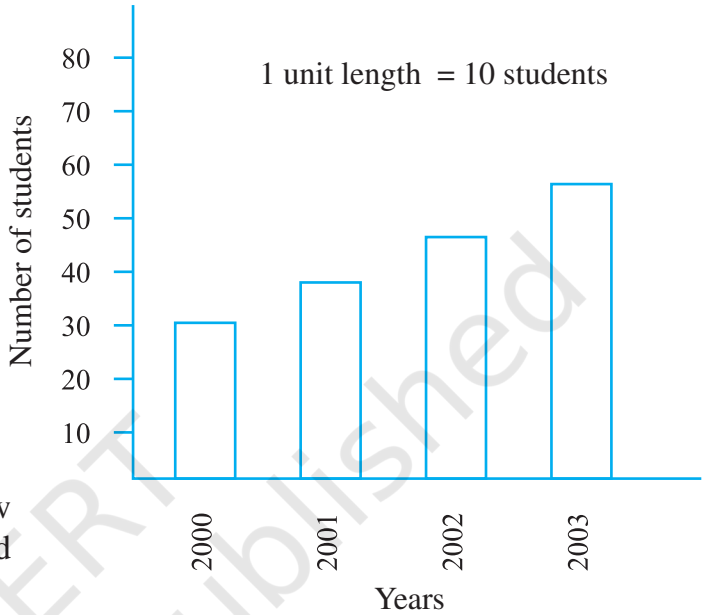

: Read the adjoining bar graph showing the number of students in a particular class of a school.

Answer the following questions :

(a) What is the scale of this graph?

(b) How many new students are added every year?

(c) Is the number of students in the year 2003 twice that in the year 2000?

Solution : (a) The scale is 1 unit length equals 10 students.

Try (b) and (c) for yourself.

EXERCISE 9.3

1.

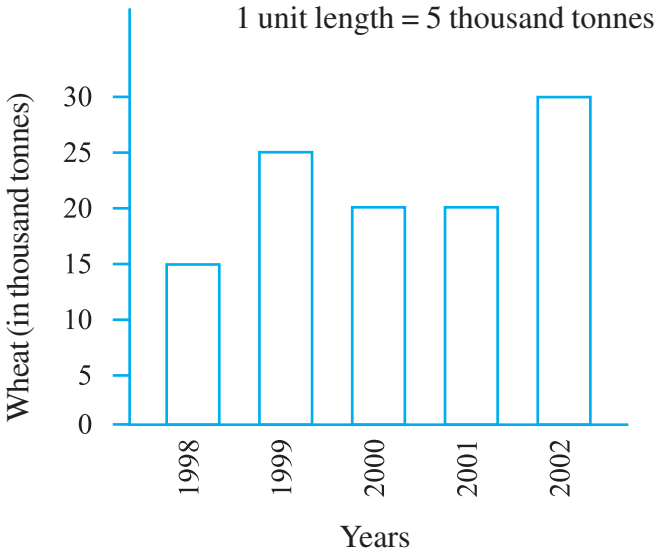

The bar graph given alongside shows the amount of wheat purchased by government during the year 1998-2002.

Read the bar graph and write down your observations. In which year was

(a) the wheat production maximum?

(b) the wheat production minimum?

Downloaded from https:// www.studiestoday.com

Downloaded from https:// www.studiestoday.com

2.

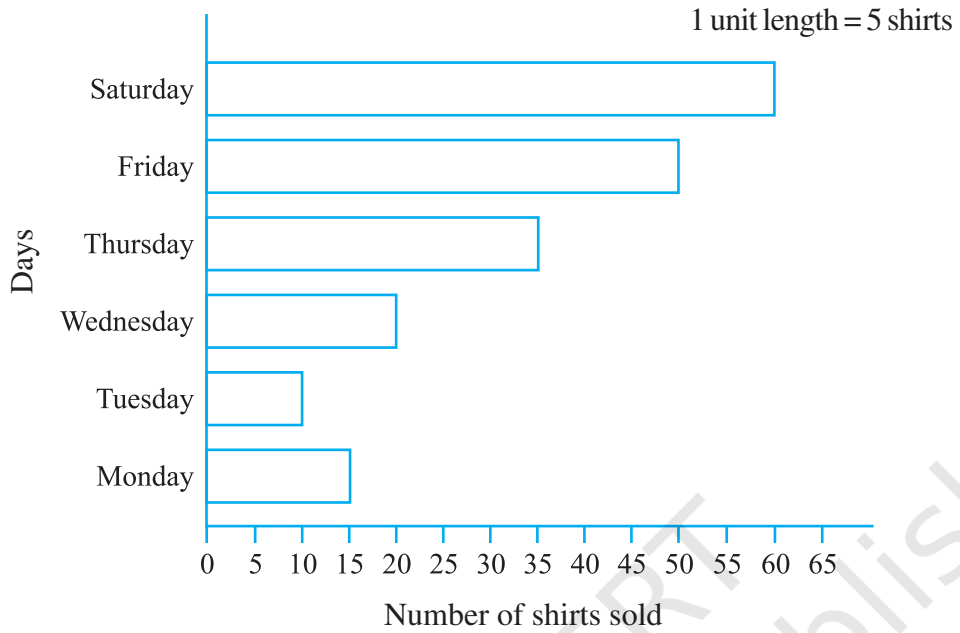

Observe this bar graph which is showing the sale of shirts in a ready made shop from Monday to Saturday.

Now answer the following questions :

(a) What information does the above bar graph give?

(b) What is the scale chosen on the horizontal line representing number of shirts?

(c) On which day were the maximum number of shirts sold? How many shirts were sold on that day?

(d) On which day were the minimum number of shirts sold?

(e) How many shirts were sold on Thursday?

3.

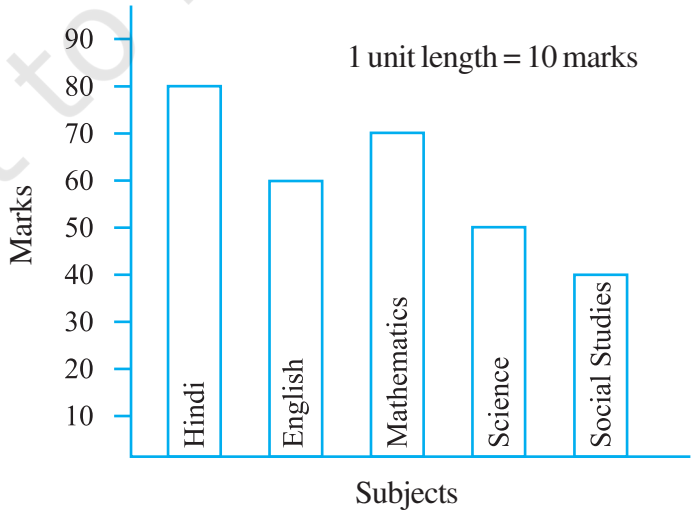

Observe this bar graph which shows the marks obtained by Aziz in half-yearly examination in different subjects.

Answer the given questions.

(a) What information does the bar graph give?

(b) Name the subject in which Aziz scored maximum marks.

(c) Name the subject in which he has scored minimum marks.

Downloaded from https:// www.studiestoday.com

Downloaded from https:// www.studiestoday.com

(d) State the name of the subjects and marks obtained in each of them.

9.7.2 Drawing a bar graph

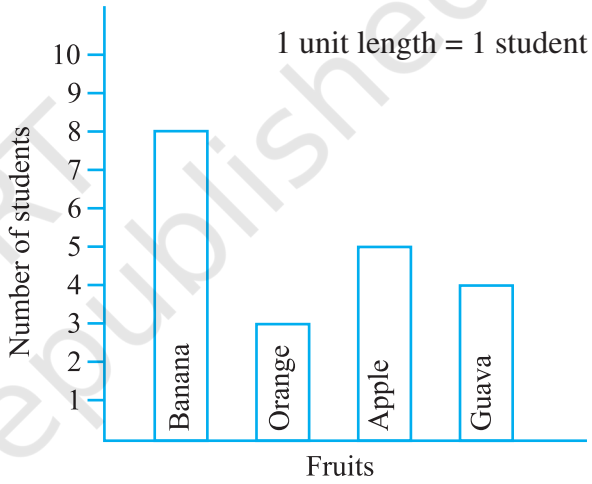

Recall the example where Ronald (section 9.3) had prepared a table representing choice of fruits made by his classmates. Let us draw a bar graph for this data.

Name of fruits	Banana	Orange	Apple	Guava
Number of students	8	3	5	4

First of all draw a horizontal line and a vertical line. On the horizontal line we will draw bars representing each fruit and on vertical line we will write numerals representing number of students.

Let us choose a scale. It means we first decide how many students will be represented by unit length of a bar.

Here, we take 1 unit length to represent 1 student only.

We get a bar graph as shown in adjoining figure.

Example 10

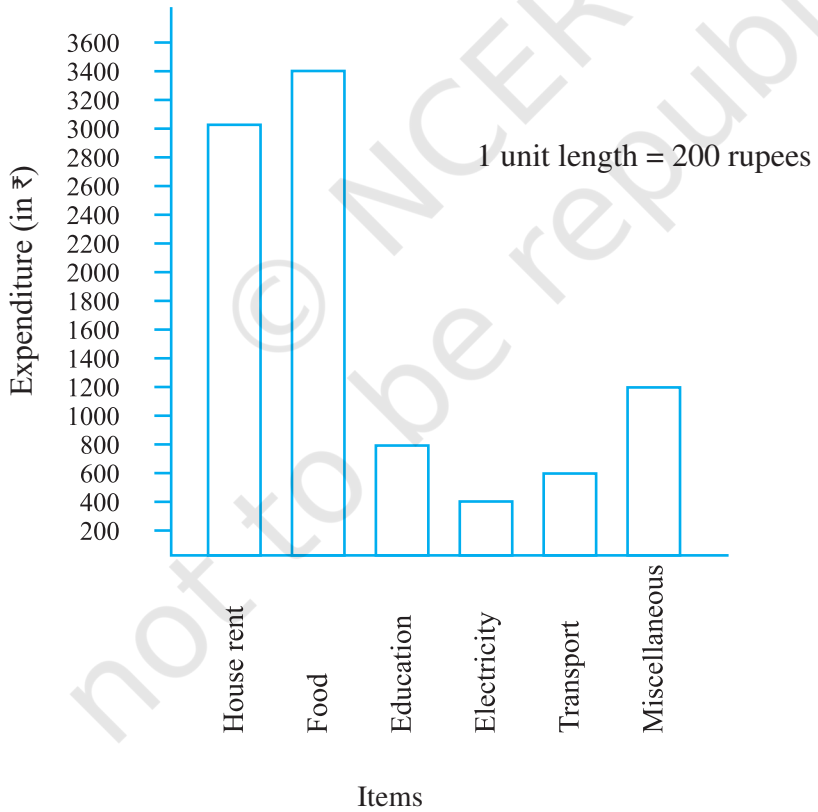

: Following table shows the monthly expenditure of Imran's family on various items.

Items	**Expenditure (in ₹)**
House rent	3000
Food	3400
Education	800
Electricity	400
Transport	600
Miscellaneous	1200

To represent this data in the form of a bar diagram, here are the steps.

(a) Draw two perpendicular lines, one vertical and one horizontal.

(b) Along the horizontal line, mark the 'items' and along the vertical line, mark the corresponding expenditure.

Downloaded from https:// www.studiestoday.com

Downloaded from https:// www.studiestoday.com

(c) Take bars of same width keeping uniform gap between them.

(d) Choose suitable scale along the vertical line. Let 1 unit length = ₹ 200 and then mark the corresponding values.

Calculate the heights of the bars for various items as shown below.

House rent	:	3000	÷	200	=	15 units
Food	:	3400	÷	200	=	17 units
Education	:	800	÷	200	=	4 units
Electricity	:	400	÷	200	=	2 units
Transport	:	600	÷	200	=	3 units
Miscellaneous	:	1200	÷	200	=	6 units

© NCERT not to be republished

Downloaded from https:// www.studiestoday.com

Downloaded from https:// www.studiestoday.com

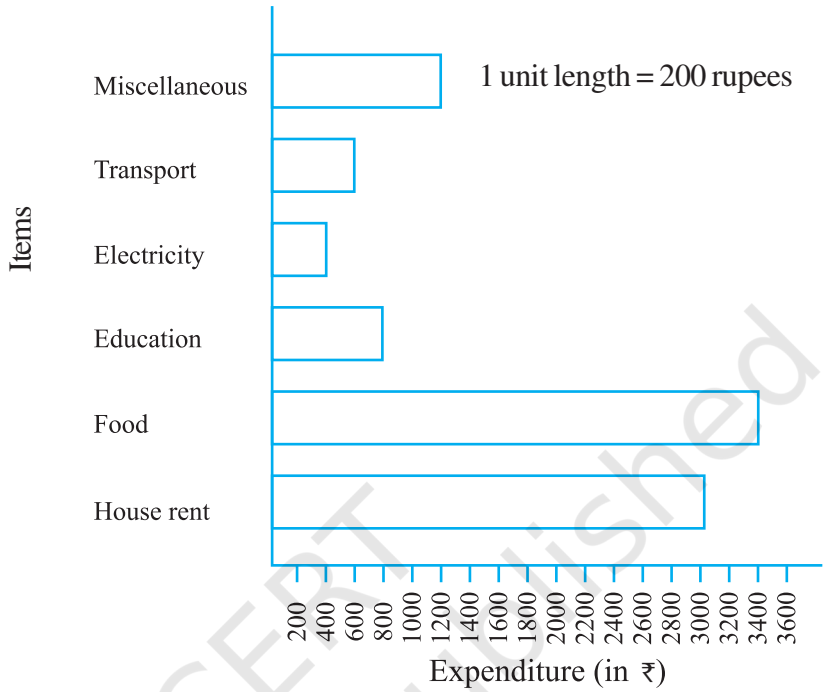

Same data can be represented by interchanging positions of items and expenditure as shown below :

Do This

1. Along with your friends, think of five more situations where we can have data.
   For this data, construct the tables and represent them using bar graphs.

EXERCISE 9.4

1. A survey of 120 school students was done to find which activity they prefer to do in their free time.

Preferred activity	Number of students
Playing	45
Reading story books	30
Watching TV	20
Listening to music	10
Painting	15

Draw a bar graph to illustrate the above data taking scale of 1 unit length = 5 students.

Which activity is preferred by most of the students other than playing?

Downloaded from https:// www.studiestoday.com

Downloaded from https:// www.studiestoday.com

2. The number of Mathematics books sold by a shopkeeper on six consecutive days is shown below :

Days	Sunday	Monday	Tuesday	Wednesday	Thursday	Friday
Number of books sold	65	40	30	50	20	70

Draw a bar graph to represent the above information choosing the scale of your choice.

3. Following table shows the number of bicycles manufactured in a factory during the years 1998 to 2002. Illustrate this data using a bar graph. Choose a scale of your choice.

Years	Number of bicycles manufactured
1998	800
1999	600
2000	900
2001	1100
2002	1200

(a) In which year were the maximum number of bicycles manufactured?

(b) In which year were the minimum number of bicycles manufactured?

4. Number of persons in various age groups in a town is given in the following table.

Age group (in years)	1-14	15-29	30-44	45-59	60-74	75 and above
Number of persons	2 lakhs	1 lakh 60 thousands	1 lakh 20 thousands	1 lakh 20 thousands	80 thousands	40 thousands

Draw a bar graph to represent the above information and answer the following questions. (take 1 unit length = 20 thousands)

(a) Which two age groups have same population?

(b) All persons in the age group of 60 and above are called senior citizens. How many senior citizens are there in the town?

© NCERT not to be republished

Downloaded from https:// www.studiestoday.com

Downloaded from https:// www.studiestoday.com

What have we discussed?

1. We have seen that data is a collection of numbers gathered to give some information.
2. To get a particular information from the given data quickly, the data can be arranged in a tabular form using tally marks.
3. We learnt how a pictograph represents data in the form of pictures, objects or parts of objects. We have also seen how to interpret a pictograph and answer the related questions. We have drawn pictographs using symbols to represent a certain number of items or things. For example, 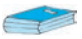 = 100 books.
4. We have discussed how to represent data by using a bar diagram or a bar graph. In a bar graph, bars of uniform width are drawn horizontally or vertically with equal spacing between them. The length of each bar gives the required information.
5. To do this we also discussed the process of choosing a scale for the graph. For example, 1 unit = 100 students. We have also practised reading a given bar graph. We have seen how interpretations from the same can be made.

© NCERT not to be republished

Downloaded from https:// www.studiestoday.com